Organic Chemistry c3444y

2nd Hour Exam

Monday, Mar. 29, 1999
Prof. Leighton

Name:_____ **ID#**_____

Signature:_____

- Write your name on every page.
- The exam is 5 pages long (*not* including this one). Please make sure you have all of the pages.
- Stay calm, and write complete but succinct answers. **Good Luck!**

Question 1 (20 pts): _____

Question 2 (30 pts): _____

Question 3 (20 pts): _____

Question 4 (15 pts): _____

Question 5 (15 pts): _____

Total (100 pts):_____

Name: _____

1. Provide detailed mechanisms for the following transformations:

a. (10 pts)

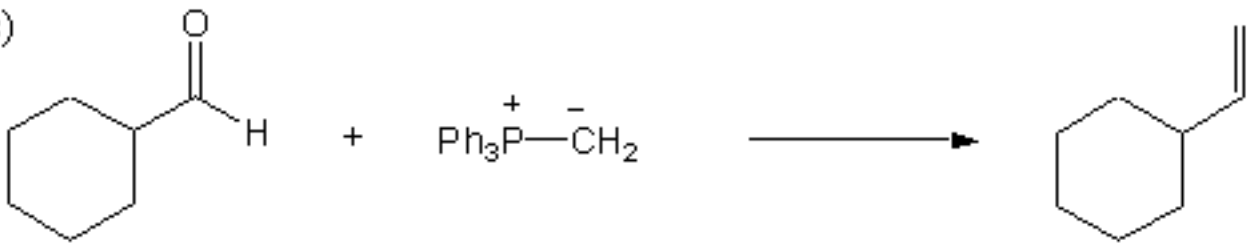

b. (10 pts)

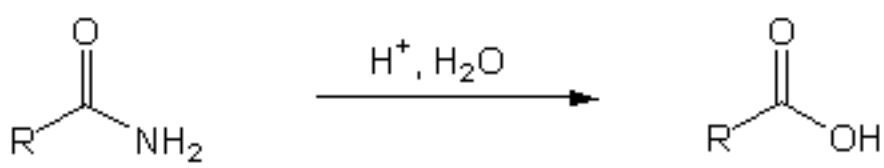

Name: _____

2. Predict the major product of the following reactions:

a. (10 pts)

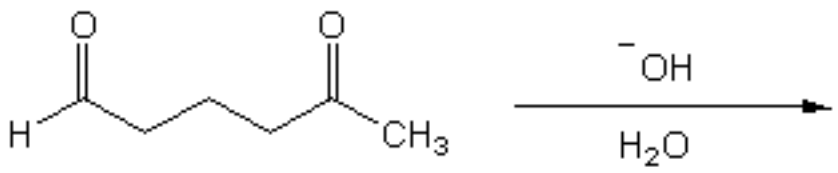

b. (10 pts)

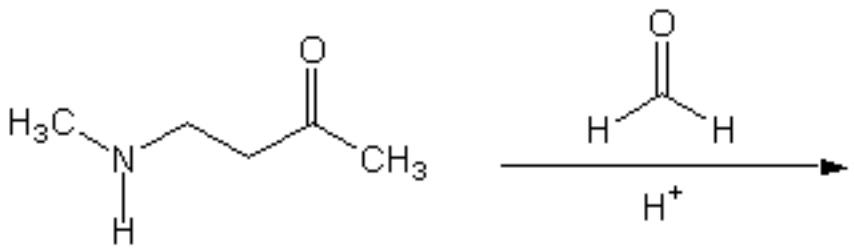

c. (10 pts)

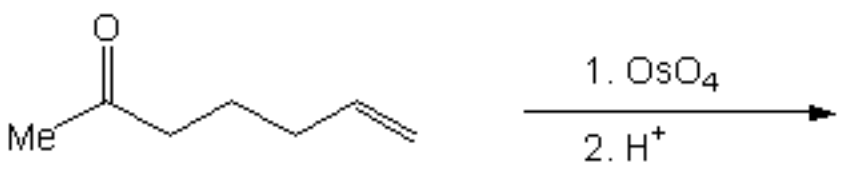

3.

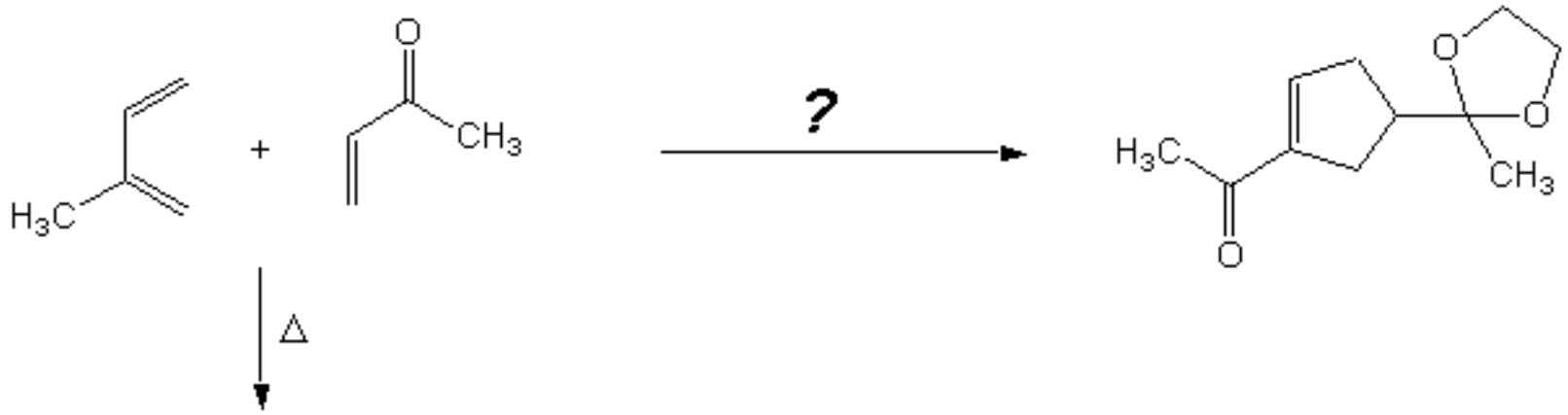

(20 pts) Propose a synthesis of the illustrated target from the provided starting materials. It will be helpful to work backward from the product one step and forward from the starting materials one step, and then see if you can link them. The reaction conditions are provided for the first step.

4.

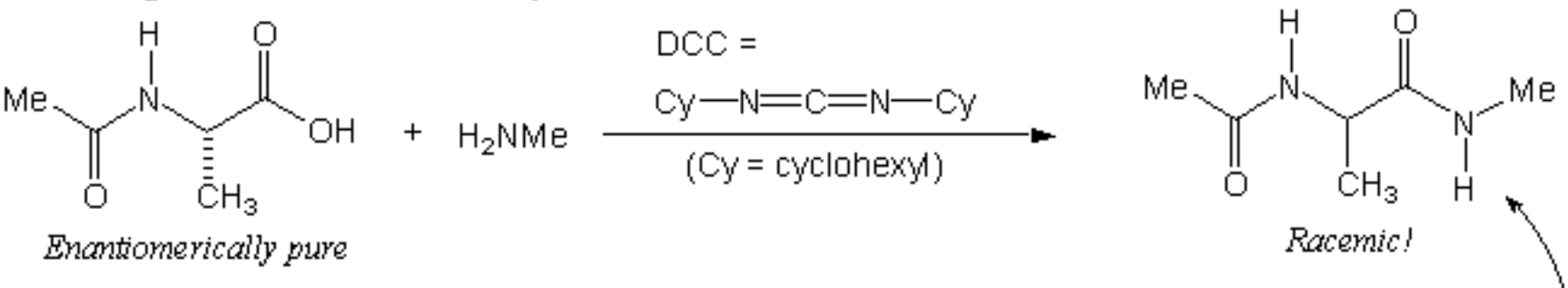

It has been observed that the illustrated carboxylic acid can undergo racemization during DCC-mediated amide synthesis:

It has been established that the carboxylic acid and the DCC react to form an azlactone, and that it is the azlactone which undergoes racemization:

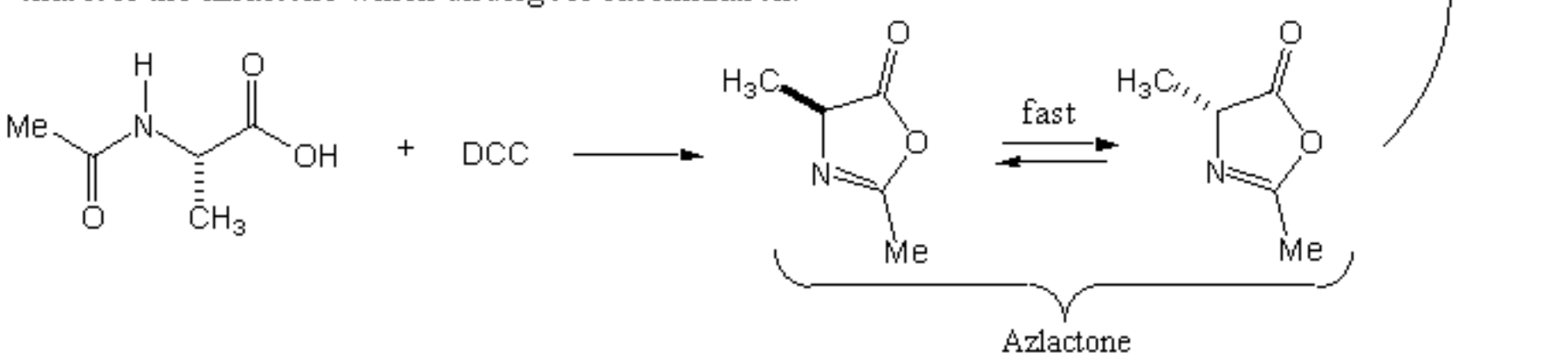

(15 pts) Provide a mechanism for the formation of the azlactone, and then for the reaction of the azlactone with the methylamine to give the final amide product. Do not worry about stereochemistry here. CONTINUE YOUR ANSWER ONTO THE NEXT PAGE IF YOU NEED MORE SPACE.

4. cont'd:

5. (15 pts) Rank the four ketones shown below in order of increasing C=O stretching frequency in the IR spectra.

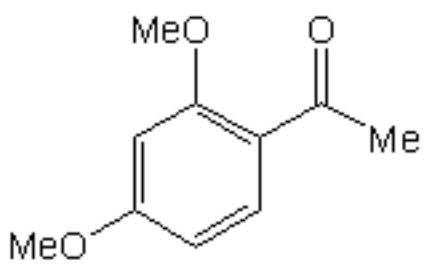

A

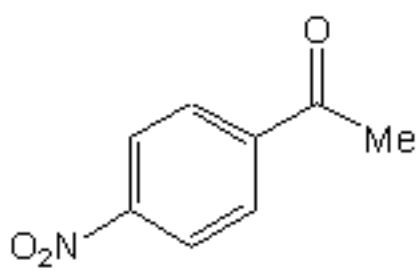

B

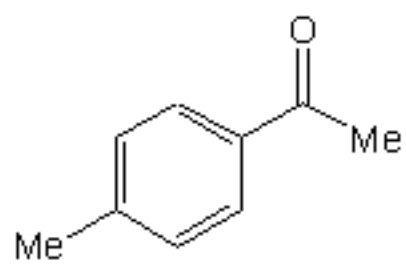

C

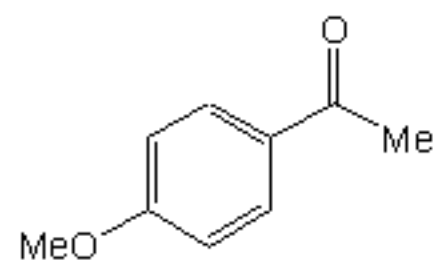

D